Exercise worksheet 3: Basic Cross Sections

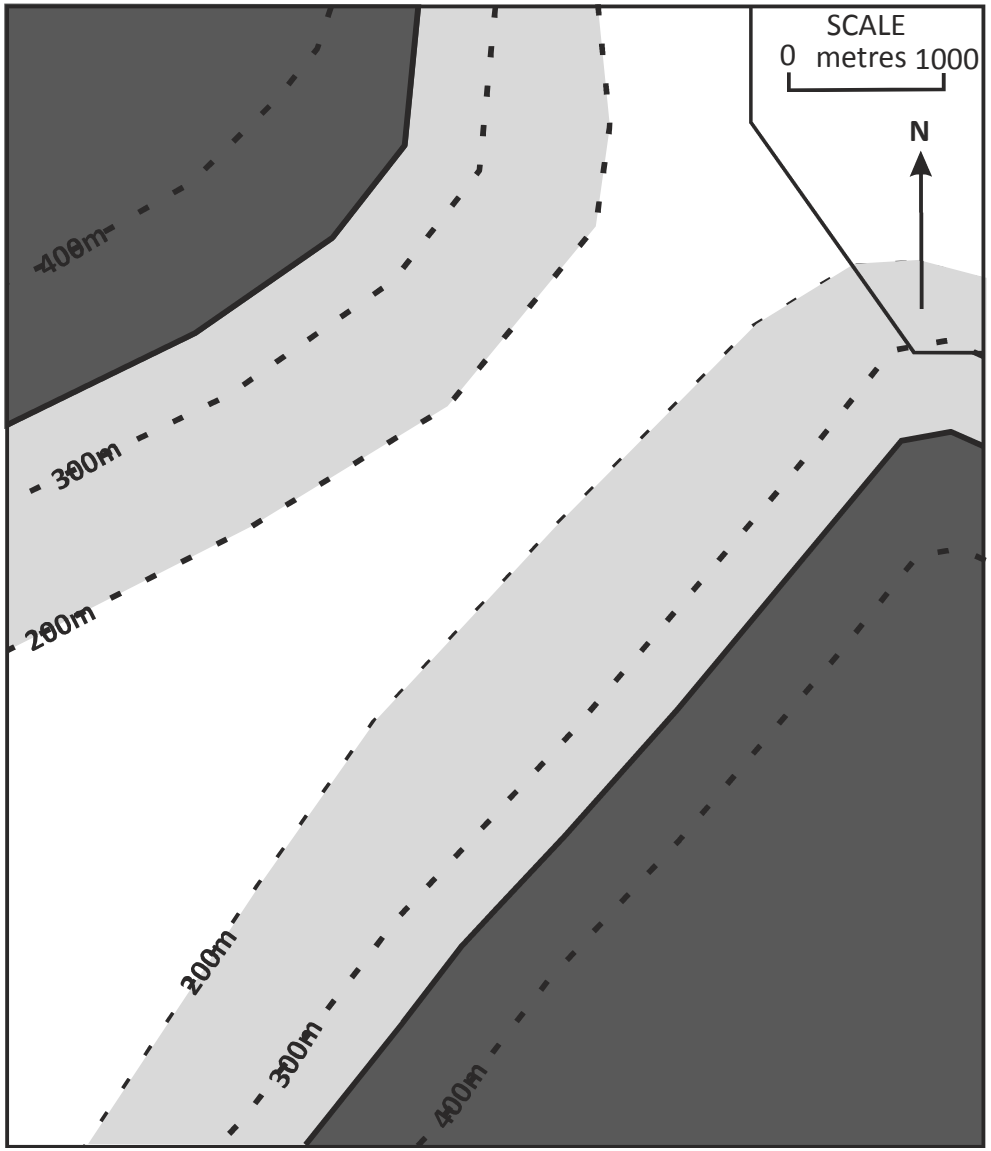

Example: Work through this example with the presentation for exercise 3.

Example: Use this graph paper to draw your cross section for the example.

KEY

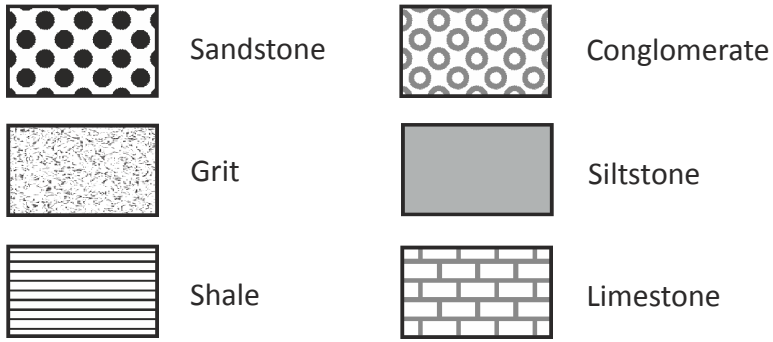

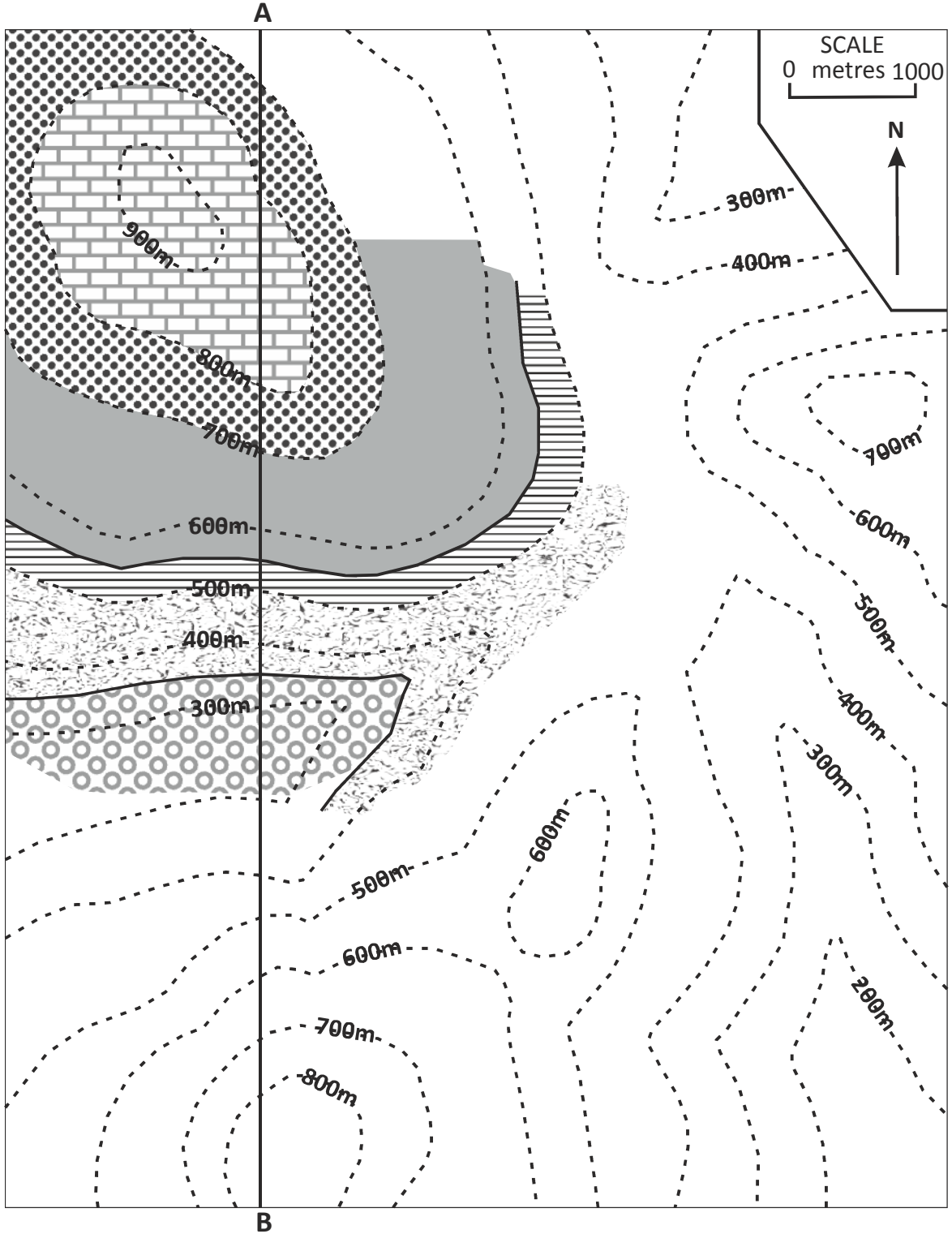

Problem: Work through this problem by yourself then review the presentation for the answers.

Questions

Geological outcrops are shown in the NW corner of the map.

- Complete the geological outcrops over the whole map.
- Draw a vertical columns showing each of the beds in stratigraphic order and to scale (use a scale of 1cm = 100m). Indicate the actual thickness of each bed.
- Draw a section along the line A-B.

Problem: Use this graph paper to draw your stratigraphic column for the problem.

Problem: Use this graph paper to draw your cross section for the problem.